Time: 10 Minutes	Paper Math 3	Total Marks: 10

3rd Month, 3rd Week, 2nd Day	**Syllabus:** Unit 3. Exercise # 5. Q # 7, 8, 9.

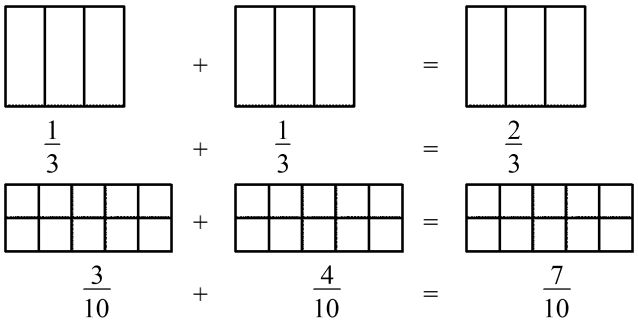

Q. Colour the figures according to the given fractions. **(10)**

دی گئی کسر کے مطابق کسر میں رنگ بھریں۔

$\frac{1}{3} + \frac{1}{3} = \frac{2}{3}$

$\frac{3}{10} + \frac{4}{10} = \frac{7}{10}$

1

Time: 10 Minutes	Paper Math 3	Total Marks: 10

3rd Month, 3rd Week, 2nd Day	**Syllabus:** Unit 3. Exercise # 5. Q # 7, 8, 9.

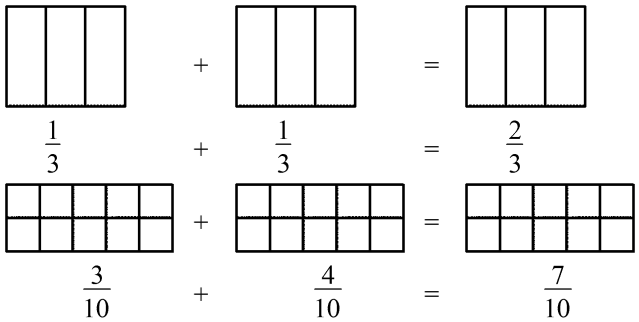

Q. Colour the figures according to the given fractions. **(10)**

دی گئی کسر کے مطابق کسر میں رنگ بھریں۔

$\frac{1}{3} + \frac{1}{3} = \frac{2}{3}$

$\frac{3}{10} + \frac{4}{10} = \frac{7}{10}$

Time: 10 Minutes	Paper Math 3	Total Marks: 10

3rd Month, 3rd Week, 2nd Day	**Syllabus:** Unit 3. Exercise # 5. Q # 7, 8, 9.

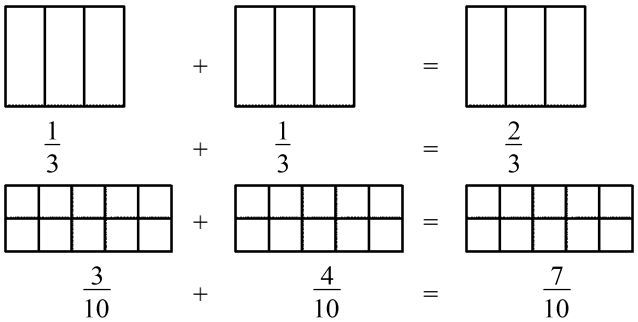

Q. Colour the figures according to the given fractions. **(10)**

دی گئی کسر کے مطابق کسر میں رنگ بھریں۔

$\frac{1}{3} + \frac{1}{3} = \frac{2}{3}$

$\frac{3}{10} + \frac{4}{10} = \frac{7}{10}$

Time: 10 Minutes	Paper Math 3	Total Marks: 10

3rd Month, 3rd Week, 2nd Day	**Syllabus:** Unit 3. Exercise # 5. Q # 7, 8, 9.

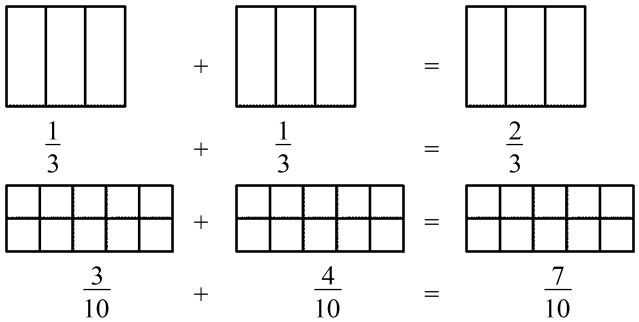

Q. Colour the figures according to the given fractions. **(10)**

دی گئی کسر کے مطابق کسر میں رنگ بھریں۔

$\frac{1}{3} + \frac{1}{3} = \frac{2}{3}$

$\frac{3}{10} + \frac{4}{10} = \frac{7}{10}$